Grade3

Maths

Name _____

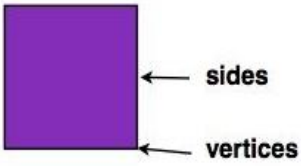

Sides and Vertices

Write how many sides and vertices each shape has.

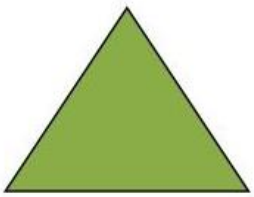

_____ sides _____ vertices

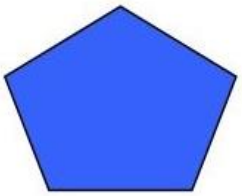

_____ sides _____ vertices

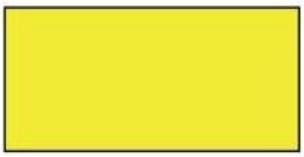

_____ sides _____ vertices

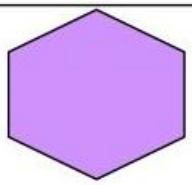

_____ sides _____ vertices

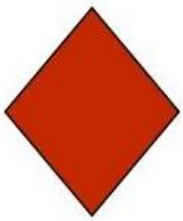

_____ sides _____ vertices

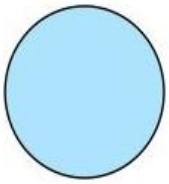

_____ sides _____ vertices

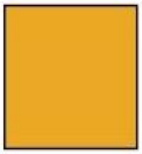

_____ sides _____ vertices

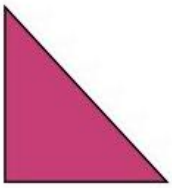

_____ sides _____ vertices